Penguin Measuring

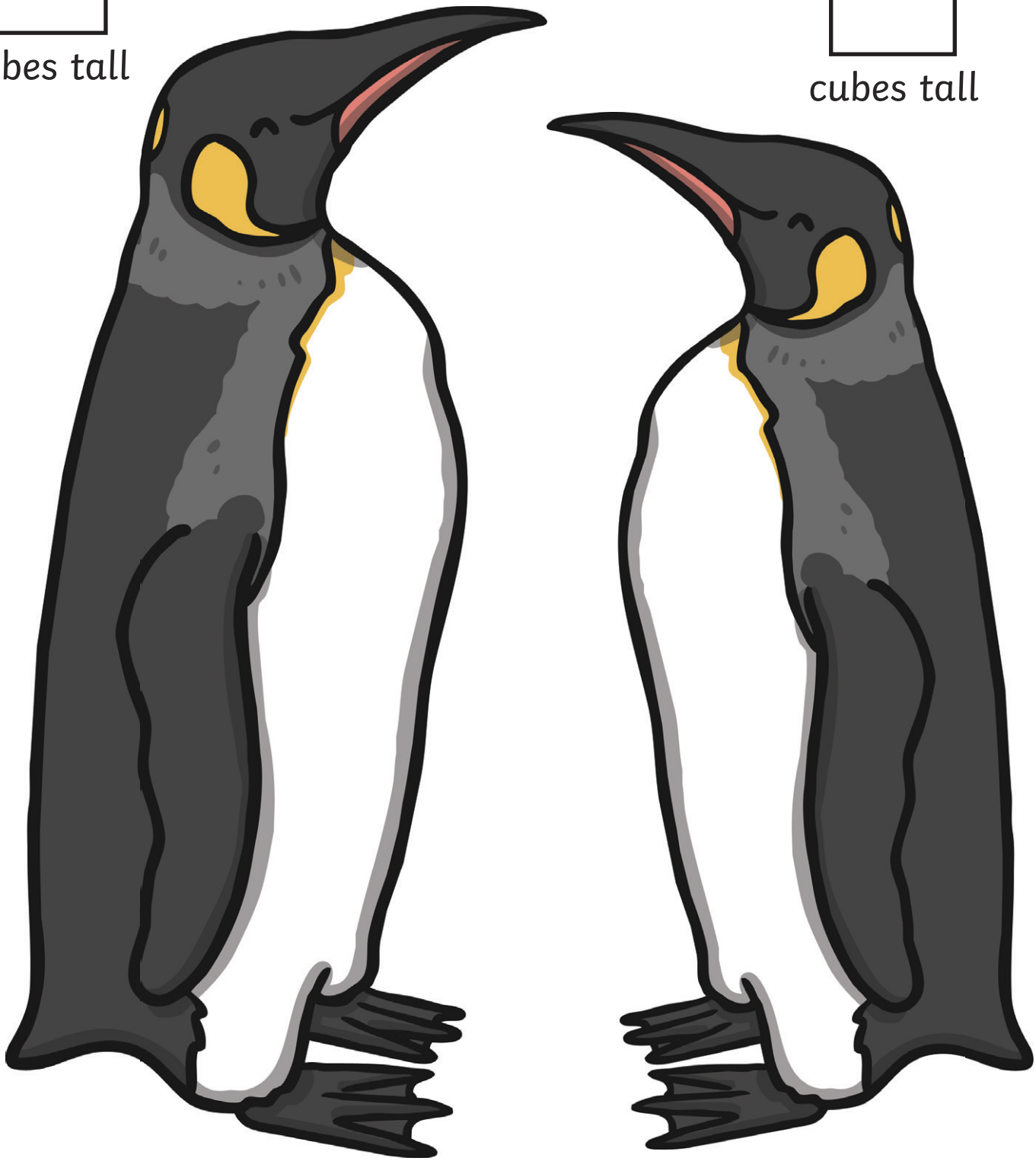

How many cubes tall are the penguins? Use your cubes to measure how tall the penguins are. Write the number of cubes in the correct box.

☐ cubes tall

☐ cubes tall

twinkl.co.uk

Penguin Measuring

How many cubes tall are the penguins? Use your cubes to measure how tall the penguins are. Write the number of cubes in the correct box.

cubes tall

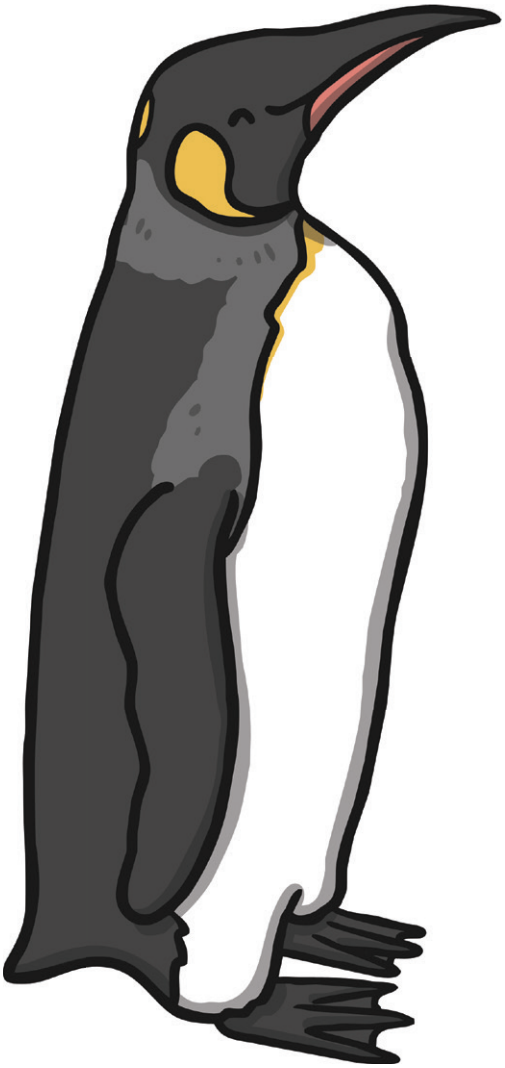

cubes tall

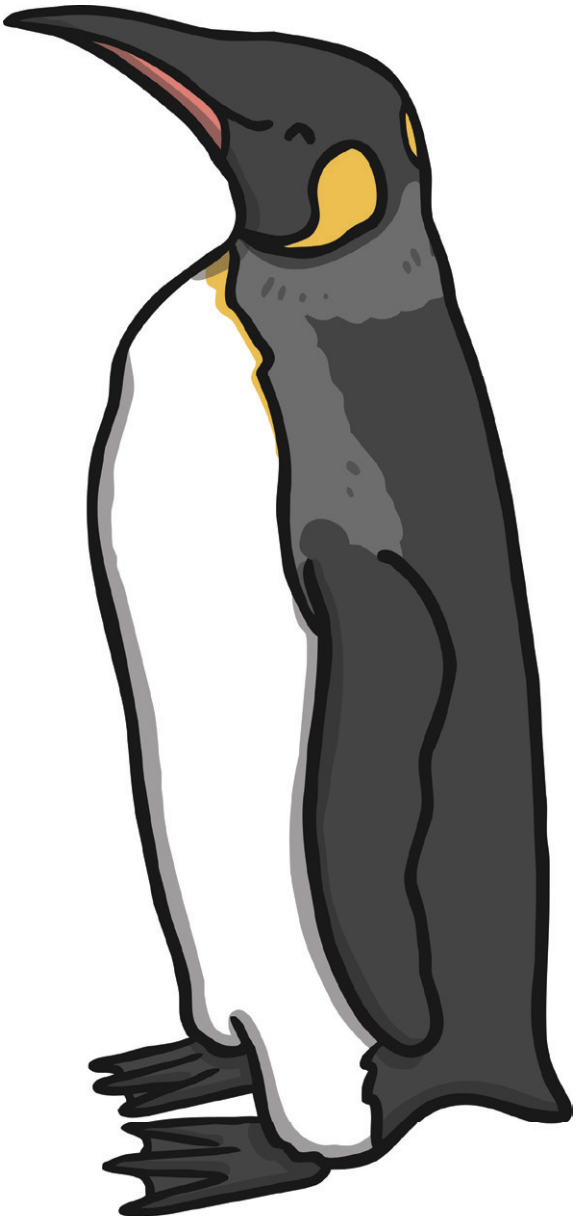

twinkl.co.uk